Useful or not?

Name _____ **Class** _____ **Date** _____

1 Look at the pictures below. Using a green pencil, circle the places where there is useful friction. Using a red pencil, circle the places where friction is not useful.

2 On each picture, write down *one* way in which friction can be increased, and *one* way in which it can be decreased.

A

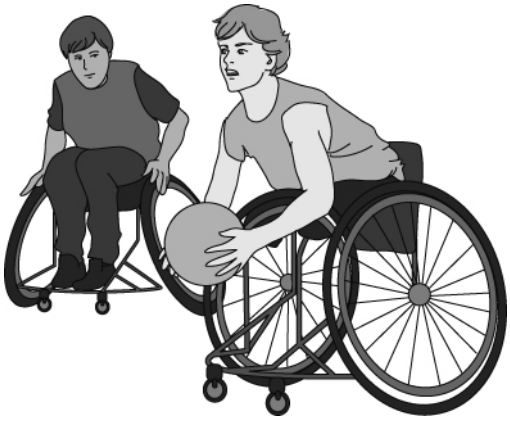

Increase friction by _____

_____

Decrease friction by _____

_____

B

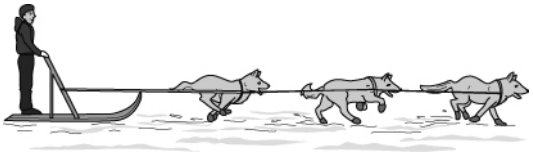

Increase friction by _____

_____

Decrease friction by _____

_____

C

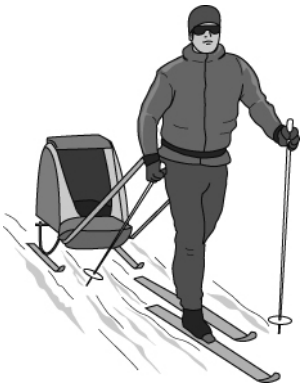

Increase friction by _____

_____

Decrease friction by _____

_____

D

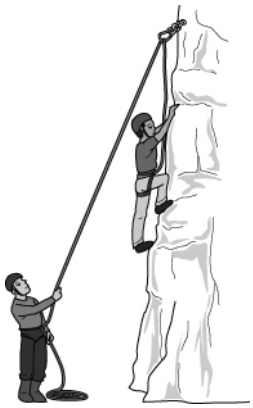

Increase friction by _____

_____

Decrease friction by _____

_____

I can…

- identify situations in which friction is helpful or not helpful
- describe how friction can be changed.

© Pearson Education Ltd 2014. Copying permitted for purchasing institution only. This material is not copyright free.