**Name** _____ **Class** _____ **Date** _____

Mark the diagrams with arrows to show the forces. Most of the pictures have more than one force.

Write in the name of each force next to the arrows you have added, if you can.

| | |
|---|---|
| **A** 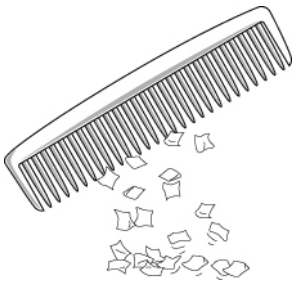 | **B** 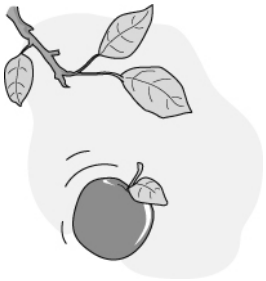 |
| **C** 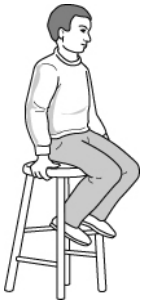 | **D** 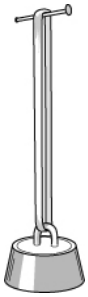 |
| **E** 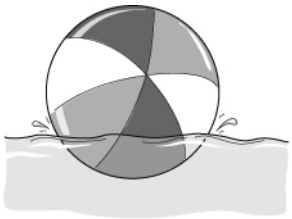 | **F** 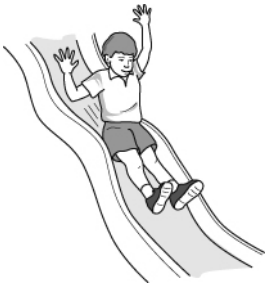 |
| **G** 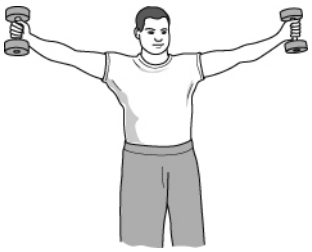 | **H** 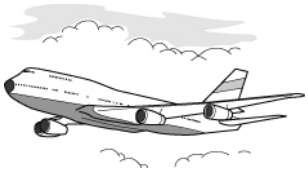 |

© Pearson Education Ltd 2014. Copying permitted for purchasing institution only. This material is not copyright free.